Algebra 1A Name_____

Volume Practice

Date_____ Period____

Find the volume of each figure. Round to the nearest tenth.

1)

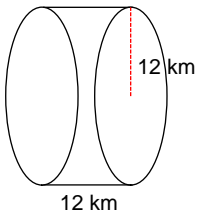

2)

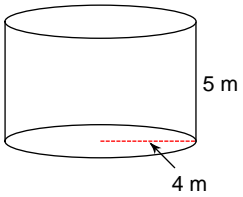

3)

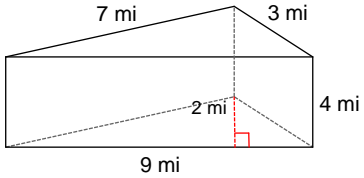

4)

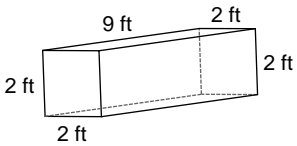

5)

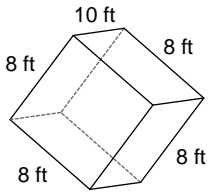

6)

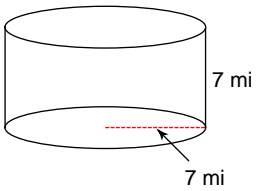

7)

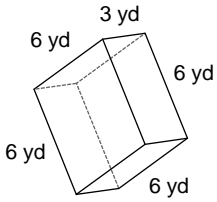

8)

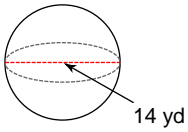

9)

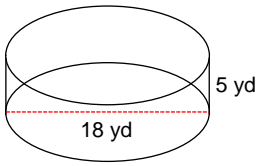

10)

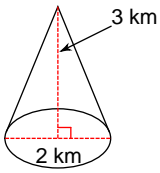